CAMBRIDGE INTERNATIONAL EXAMINATIONS
General Certificate of Education
Advanced Subsidiary Level and Advanced Level

DESIGN AND TECHNOLOGY 9705/03

Paper 3

May/June 2003

2 hours 30 minutes

Additional Materials: Answer paper
A3 Drawing paper (5 sheets)
A range of design drawing equipment

READ THESE INSTRUCTIONS FIRST

Write your name, Centre number and candidate number in the spaces provided on the answer paper/answer booklet.

Section A
Answer any **two** questions from **one** of the Parts **A**, **B** or **C**.

Section B
Answer **one** question.
Write your answers on the separate answer paper provided.
If you use more than one sheet of paper, fasten the sheets together.

The number of marks is given in brackets [ ] at the end of each question or part question.
All dimensions are in millimetres.
The instruction 'discuss' denotes that you should:

- examine critically the issues raised by the question;
- explain and interpret these issues as appropriate;
- introduce evidence wherever possible to support conclusions of arguments.

This document consists of **9** printed pages and **3** blank pages.

(NH/TC) S40920/1
© CIE 2003
UNIVERSITY of CAMBRIDGE
Local Examinations Syndicate
[Turn over

https://xtremepape.rs/

Section A

Answer **two** questions from **one** of the Parts **A**, **B** or **C**.

Part A – **Product Design**

1 Use sketches and notes to describe **two** different methods of manufacturing a Ø30 sphere. (The sphere may be either hollow or solid.)

For each method include details of the specific material used and methods used to ensure accuracy. [10 x 2]

2

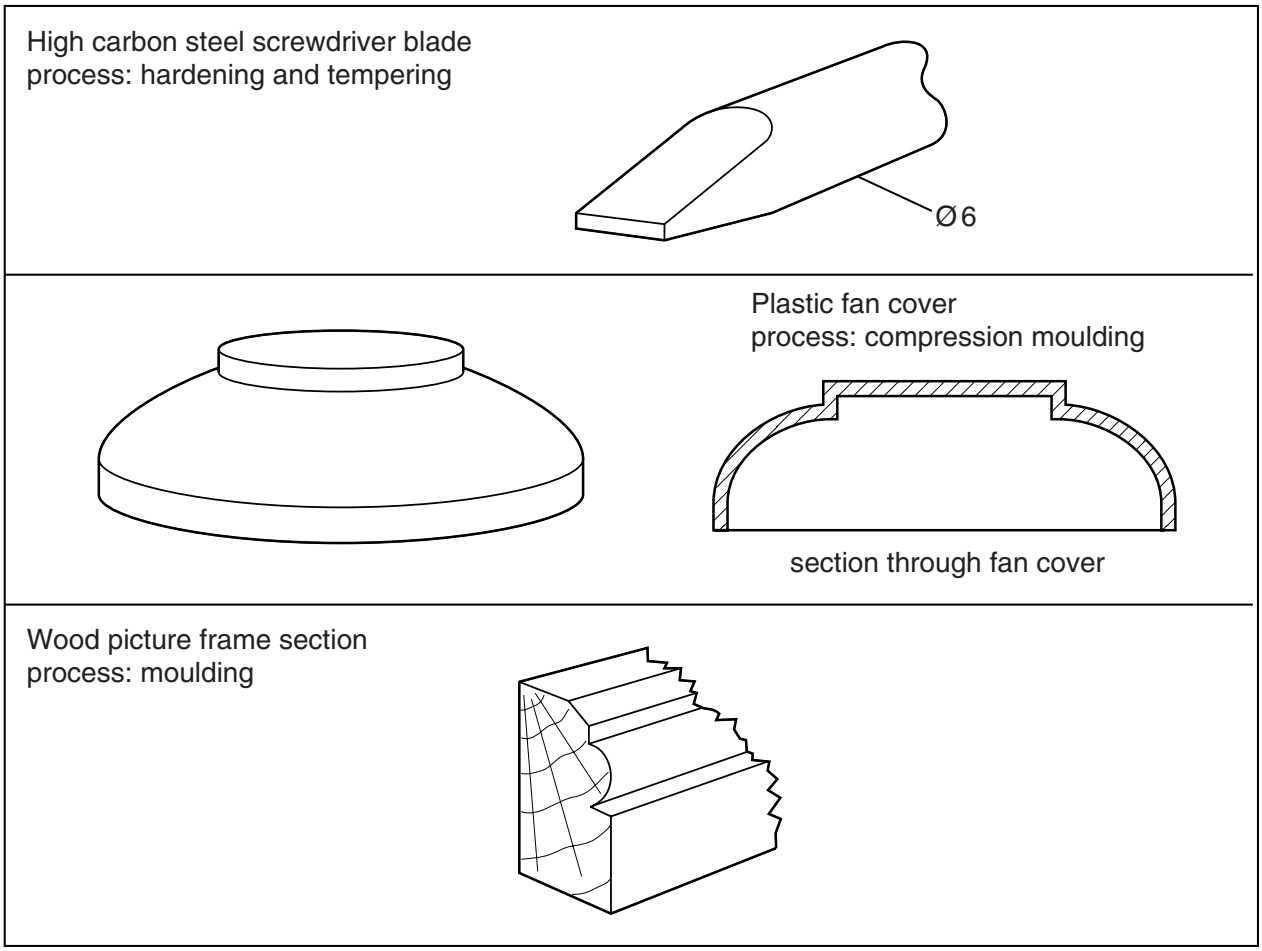

Fig. 1

Choose **two** of the items shown in Fig. 1 and for each:

(a) use sketches and notes to describe the process that relates to the chosen item; [7x2]

(b) explain why the process is particularly suitable for the production of the item. [3 x 2]

3 Discuss how designers would take into consideration cultural and aesthetic needs when designing jewellery. Use illustrations and examples to support your answer. [20]

https://xtremepape.rs/

Part B – **Practical Technology**

4 **(a)** Use examples to explain the difference between a natural and a manufactured structure. [5]

(b) Use examples to explain the difference between a monocoque and a frame structure. [5]

(c) Structures are subjected to many forces. Use **one** example for each of the following to describe the effect that forces have on, and how they are withstood by:

(i) a natural structure;

(ii) a manufactured structure. [10]

5 Increasing consumer awareness of environmental issues has led to a greater focus on the development of energy efficient products.

(a) State how energy efficiency is calculated. [2]

(b) **(i)** Identify **two** energy efficient domestic products or systems and describe the purpose of each. [4]

(ii) Explain how the energy efficiency is achieved within the products or systems identified in part **(i)**. [14]

6 Materials can be joined in many different ways.

(a) Use notes and sketches to explain the differences between soft soldering and welding (electric or gas).

Give **one** example of a suitable application of each method. [8]

(b) Describe in detail the process of preparing surfaces and applying the following adhesives to make a successful joint.

In each case, state appropriate materials to be joined.

- Epoxy resin
- Polyvinyl Acetate (PVA)
- Contact adhesive [12]

https://xtremepape.rs/

Part C – **Graphic Products**

7

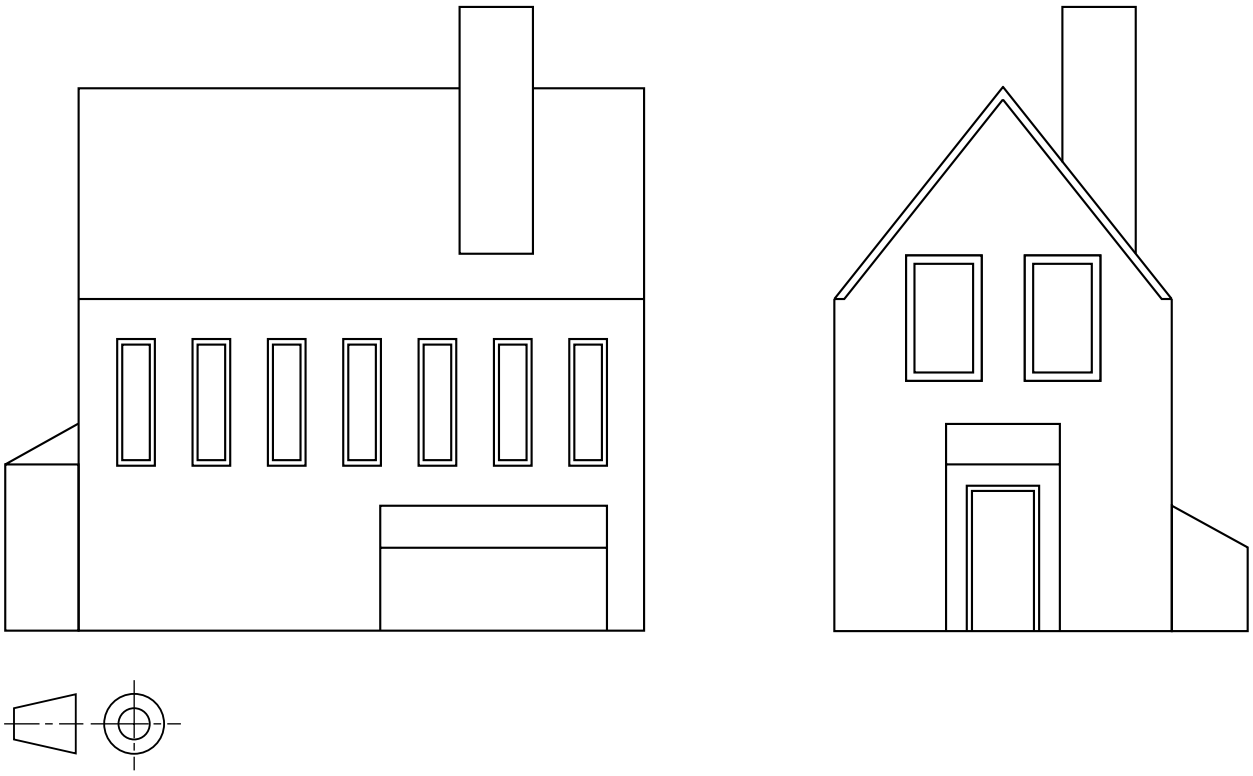

Fig. 2

Fig. 2 shows a design for a village hall.

Building contractors require a high quality presentation drawing to use on their promotional literature.

(a) Draw, approximately twice full size, a presentation view of the village hall using estimated two point perspective. [14]

(b) Render the walls, roof, windows and door to make the village hall look realistic. [6]

8 Discuss how computers have influenced the design and manufacture of products in the following areas:

- research;
- working and presentation drawings;
- stock control;
- the control of production machines. [20]

https://xtremepape.rs/

9 Graphic methods are often used to present information in a clear and easily understood form.

(a) Explain using an example:

(i) a pictogram;

(ii) a flow chart. [6]

(b)

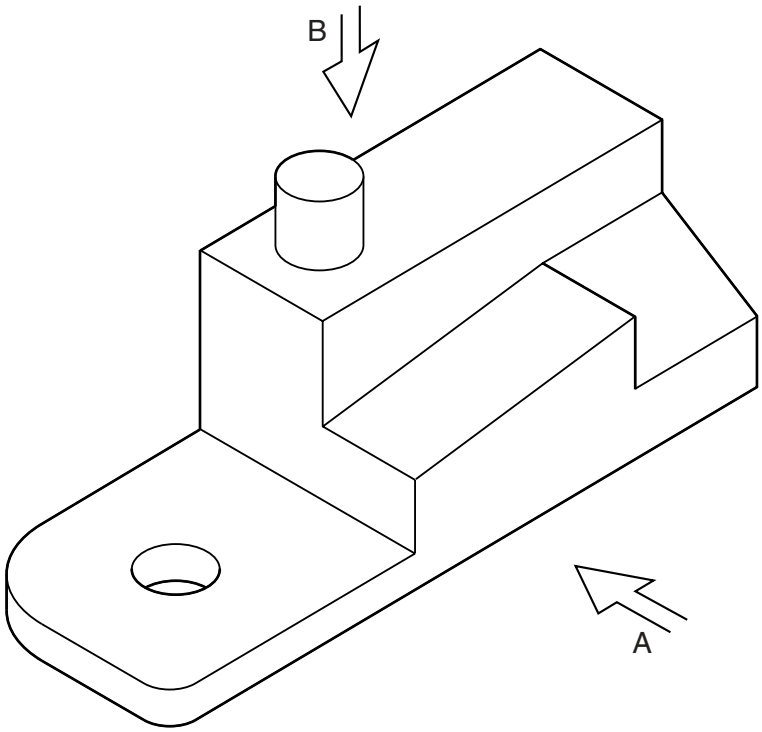

Fig. 3

Fig. 3 shows a full size isometric view of a bracket.

(i) Draw views A and B twice full size in orthographic projection. [6]

(ii) Take approximate measurements from Fig. 3 to fully dimension the drawings. [6]

(iii) Indicate the angle of projection. [2]

https://xtremepape.rs/

Section B

Answer **one** question on the A3 paper provided.

You should approach the design question of your choice in the following manner:

Analysis
Produce an analysis of the given situation/problem, which may be in written or graphical form. [5]

Specification
From the analysis produce a detailed written specification of the design requirements. [5]

Exploration
Use bold sketches and brief notes to show your exploration of ideas for a design solution, with reasons for selection. [25]

Development
Show using bold sketches and notes, the development, reasoning and composition of ideas into a single design proposal. Give details of materials, constructional and other relevant technical details. [25]

Proposed solution
Produce drawings of an appropriate kind to show the complete solution. [15]

Evaluation
Give a written evaluation of the final design solution. [5]

[Total : 80]

https://xtremepape.rs/

10

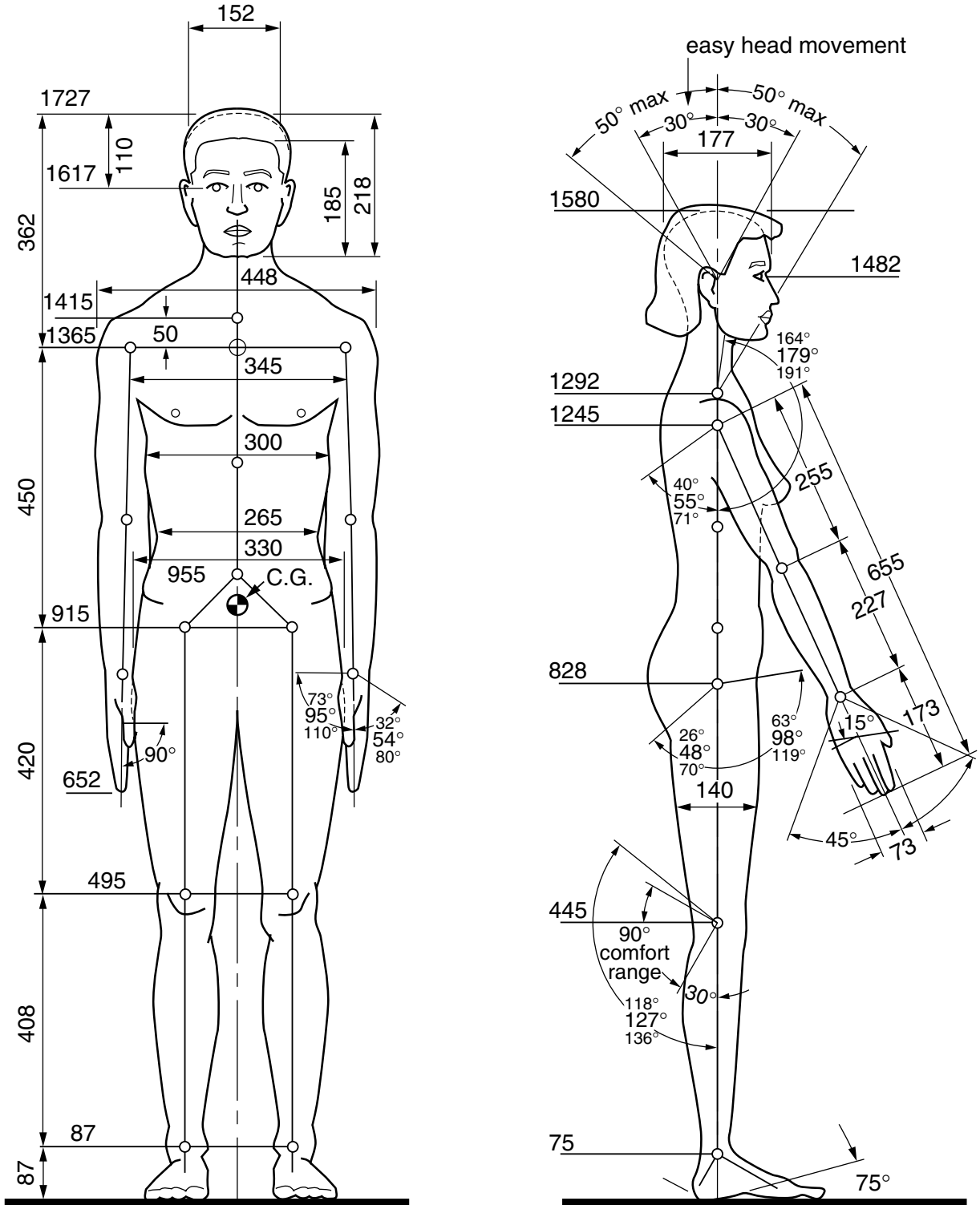

Fig. 4

A popular pastime at sunny holiday resorts is to relax on the beach, either sunbathing or reading.

Design a product that is capable of:

- safely and comfortably supporting an adult when reading or sunbathing;
- being adjusted to a range of positions from a reclining position to an upright reading position;
- being easily carried to and from the boot of a car to the beach.

To assist you in your design work, anthropometric data is given in Fig. 4

https://xtremepape.rs/

11

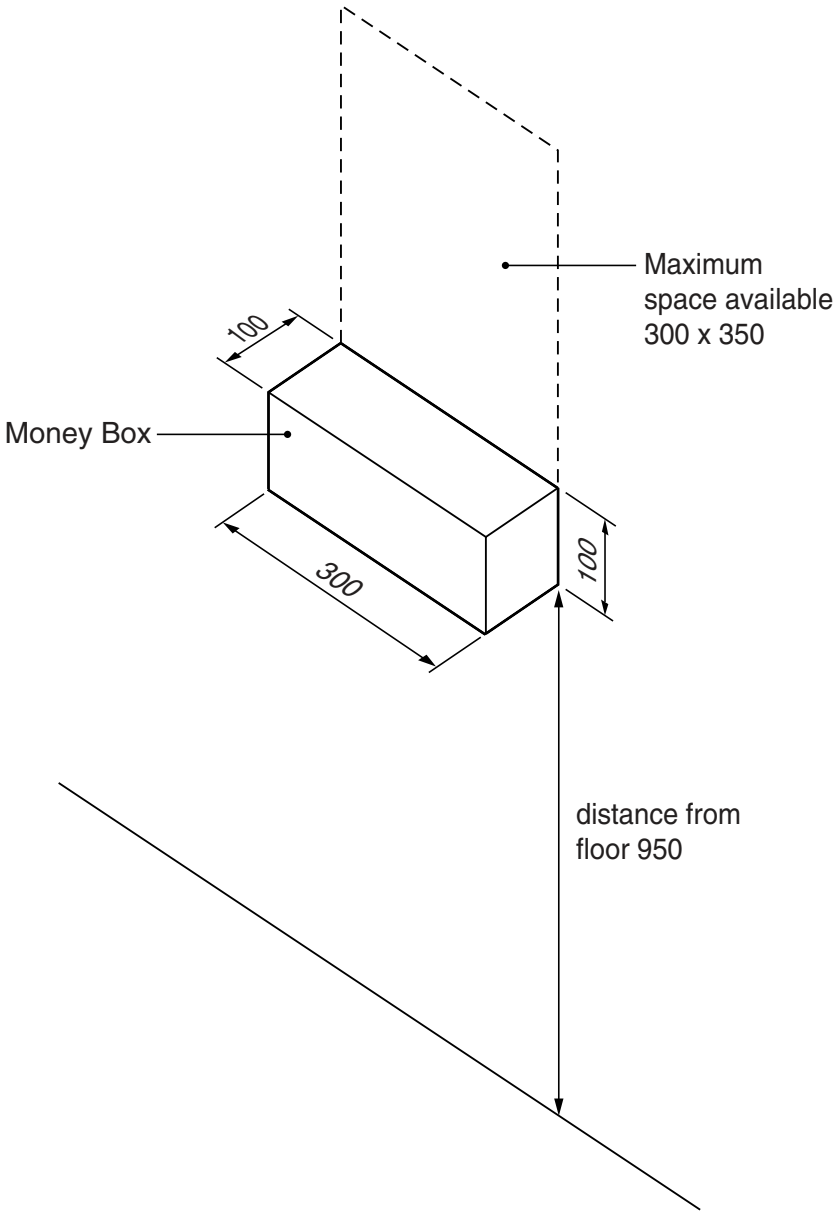

Fig. 5

Money boxes, to collect for charities, are more likely to attract attention and use if the donor has a response when a coin is deposited.

A money box is to be situated in the entrance hall of a school.

You are to design a mechanical/electronic system which is activated by inserting a coin. It is to be attached to the money box shown in Fig. 5.

The system must:

- react to the insertion of a coin by having a mechanical movement;
- use either lights or noise to amuse the donor;
- attach securely to the money box.

Details of the construction of the money box are not required

https://xtremepape.rs/

12

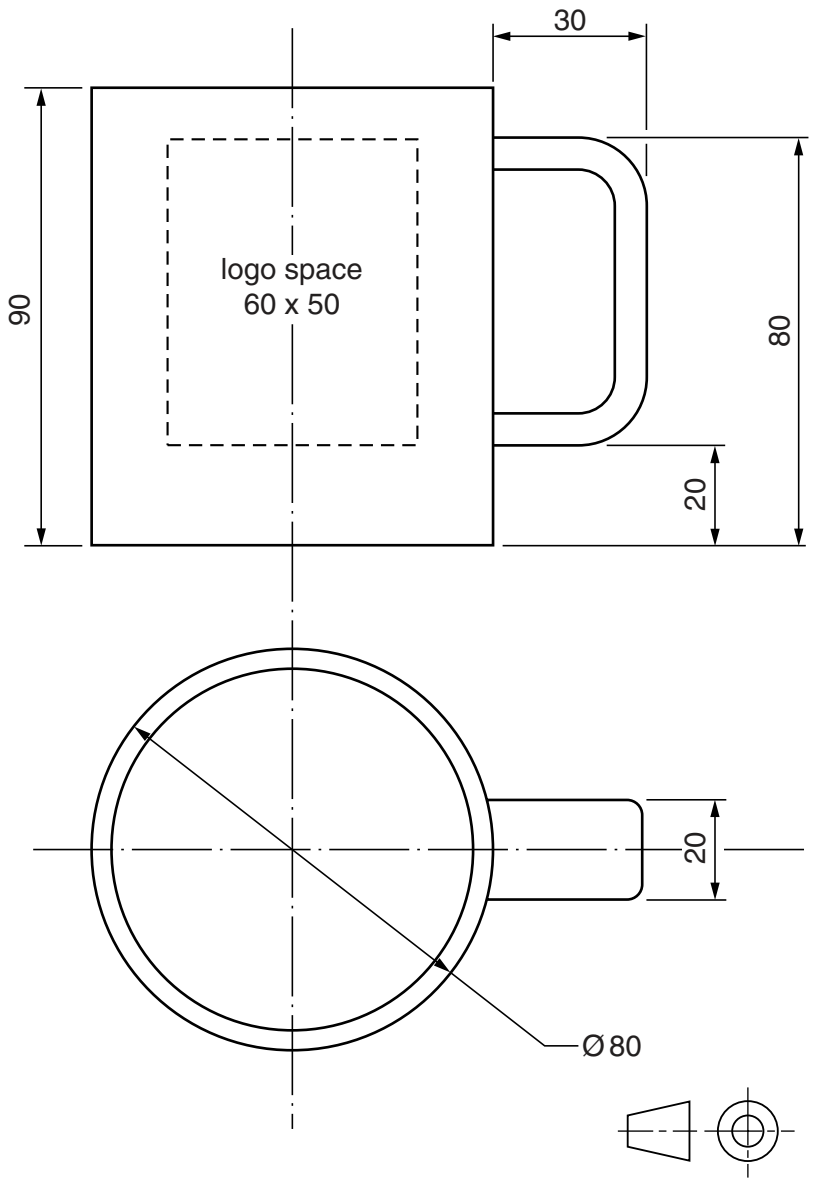

Fig. 6

A company wishes to promote a new range of fruit drinks. The drinks are designed for children and will come in three flavours:

- Annie Apple
- Laurie Lemon
- Oliver Orange

The company will promote the drinks by offering a pack of three ceramic mugs at a special price.

You are to design the following:

- a cartoon style character for **one** of the flavours. It is to be printed on the space indicated on the mug shown in Fig. 6;
- an easy to carry card package to hold and protect three mugs. Include full details of nets/developments;
- an appropriate lettering style for the flavour of your choice should be seen clearly on the packaging.

https://xtremepape.rs/

BLANK PAGE

https://xtremepape.rs/

BLANK PAGE

https://xtremepape.rs/

BLANK PAGE

https://xtremepape.rs/